Όνομα:_____

1. Κάνε τη σωστή αντιστοίχιση όπως το παράδειγμα

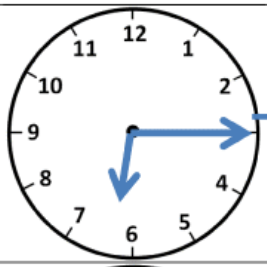	6 και τέταρτο	1:45
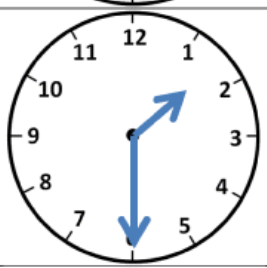	2 σκριβώς	6:15
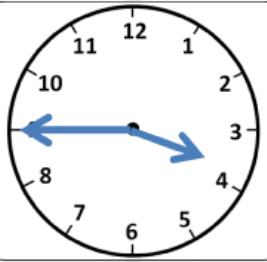	2 παρά τέταρτο	1:30
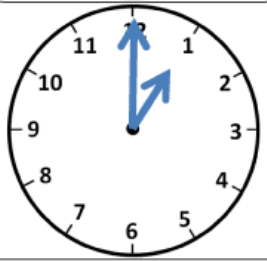	4 παρά τέταρτο	1:00
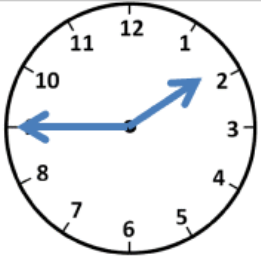	1 και μισή	3:45

Όνομα:_____

1. **Γράψε τι ώρα είναι κάτω από κάθε ρολόι ή σχεδίασε την ώρα που σου ζητάει κάθε φορά**

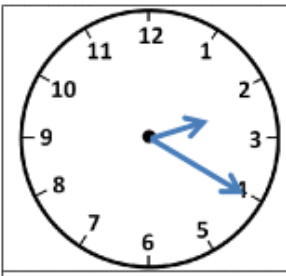	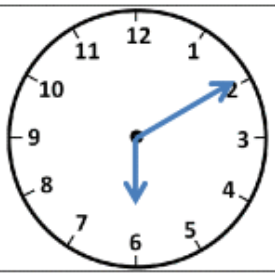	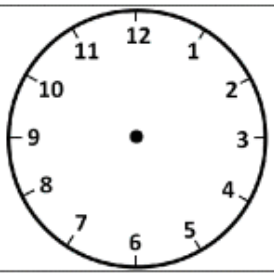	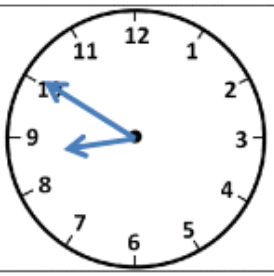
2:20		4:25	
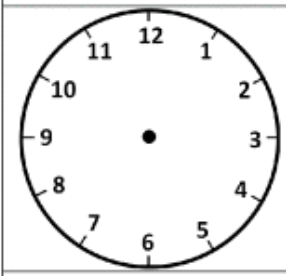	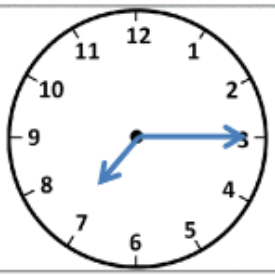	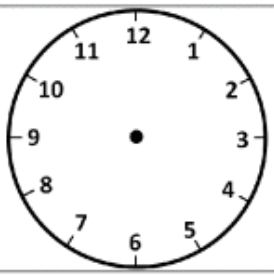	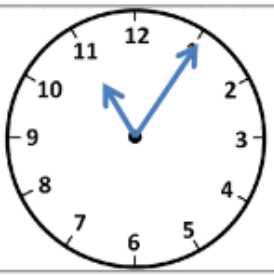
12:30		9:35	
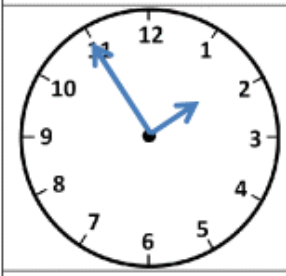	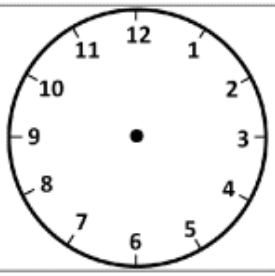	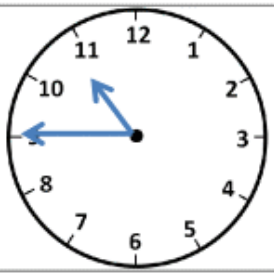	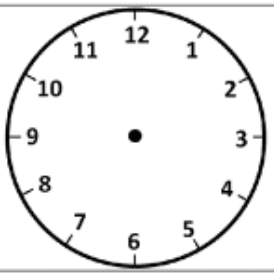
	3:40		5:00
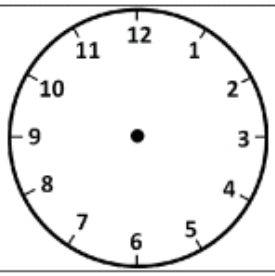	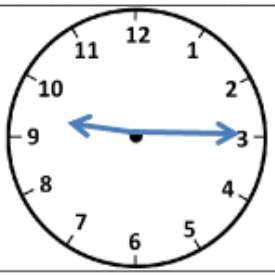	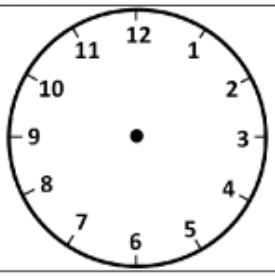	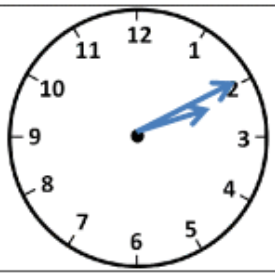
7:35		12:50	

Τι ώρα είναι;

Όνομα:_____

1. Ένωσε με μία γραμμή τα ρολόγια με τις ταμπέλες

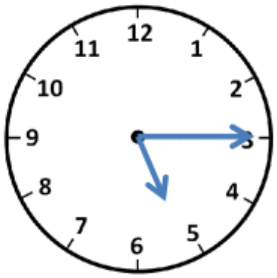

5 και τέταρτο

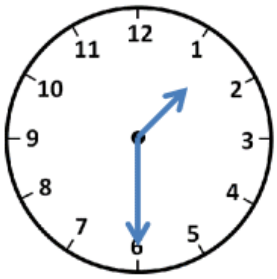

5 παρά τέταρτο

8 και μισή

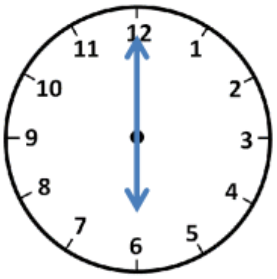

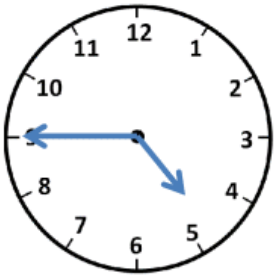

1 και μισή

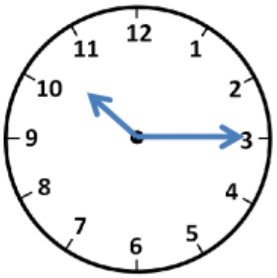

10 και τέταρτο

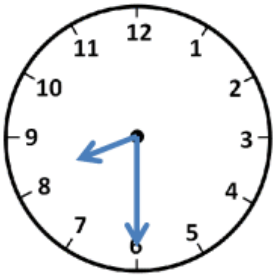

6 ακριβώς

Όνομα:_____

1.

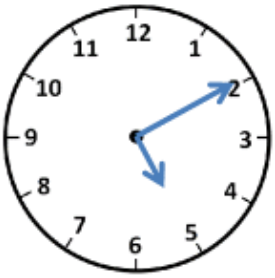

Τι ώρα είναι; Κάνε τη σωστή αντιστοίχιση

7:40

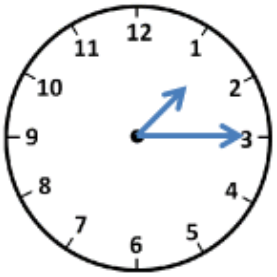

1:15

6:05

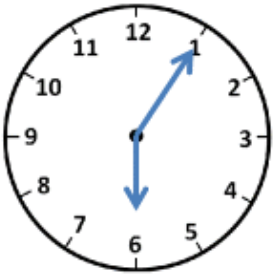

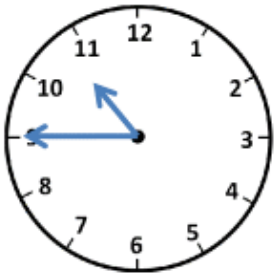

5:10

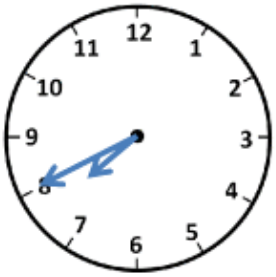

8:20

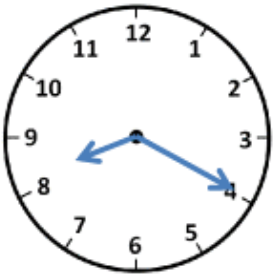

10:45

Όνομα:_____

1. Τι ώρα είναι; Κάνε τη σωστή αντιστοίχιση

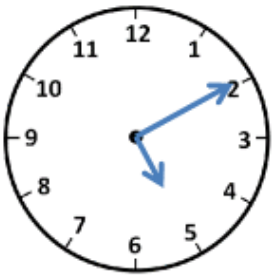

8 παρά 20

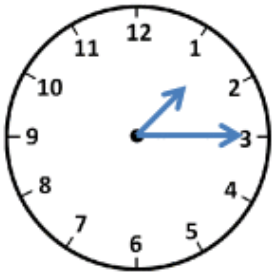

1 και τέταρτο

6 και 5

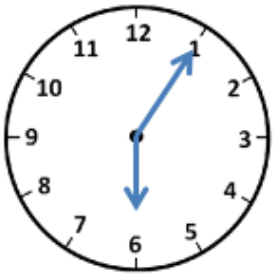

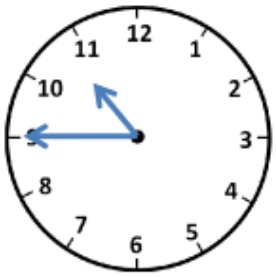

5 και 10

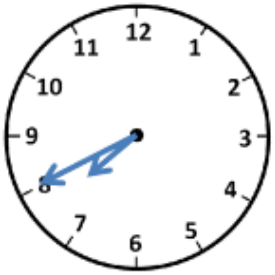

8 και 20

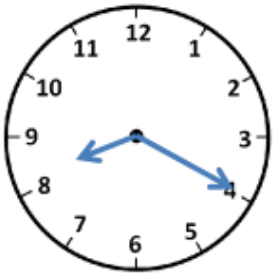

11 παρά τέταρτο

Όνομα:_____

1. Σε κάθε ρολόι συμπληρώστε είτε την ώρα είτε τους δείκτες ανάλογα με το τι λείπει κάθε φορά

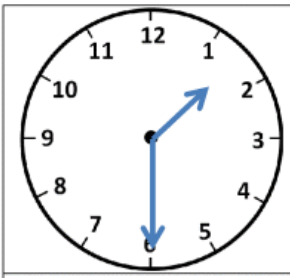	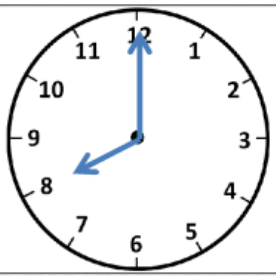	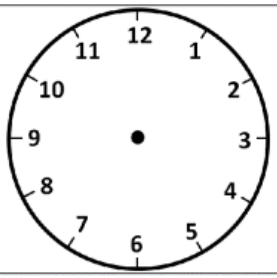	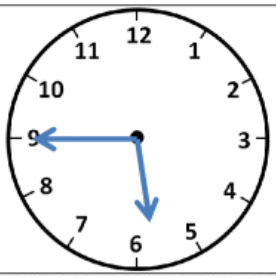
1:30		7:15	
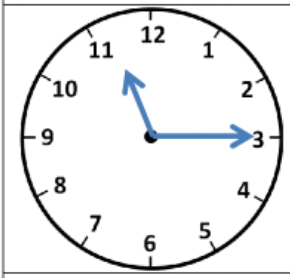	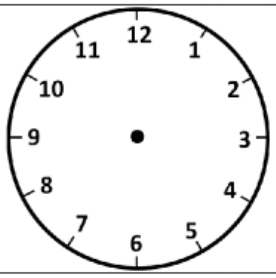	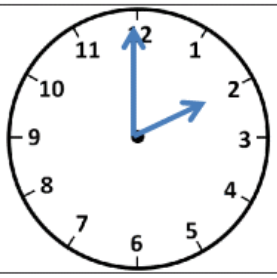	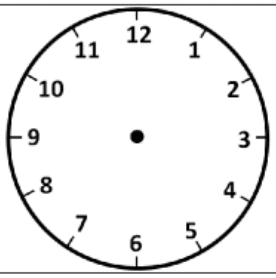
	12:30		2:45
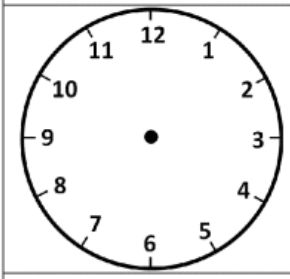	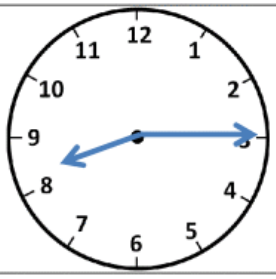	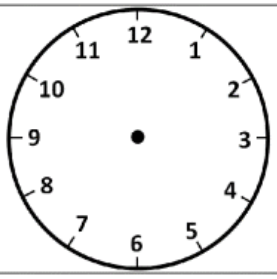	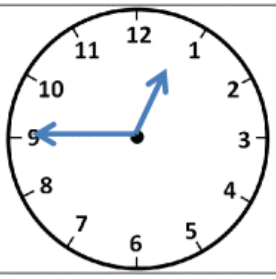
9:30		1:45	
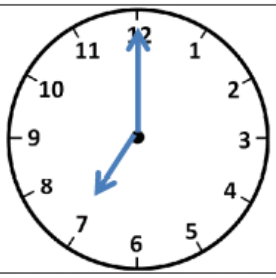	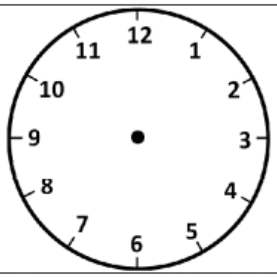	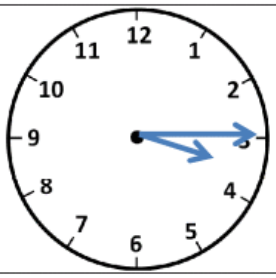	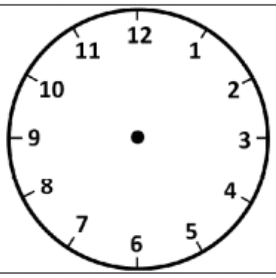
	3:30		9:45

Τι ώρα είναι;

Όνομα:_____

1.

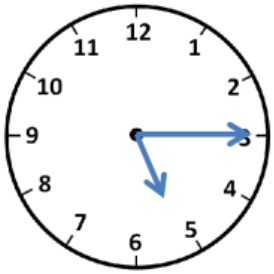

Ένωσε με μία γραμμή τα ρολόγια με τις ταμπέλες

4:45

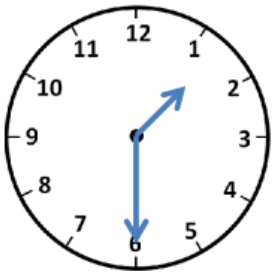

10:15

8:30

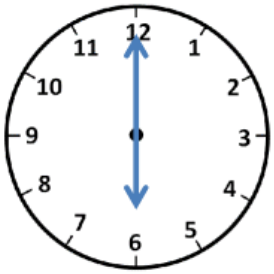

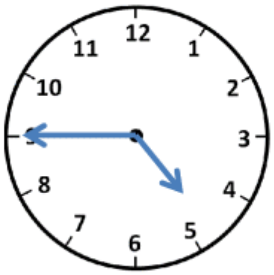

5:15

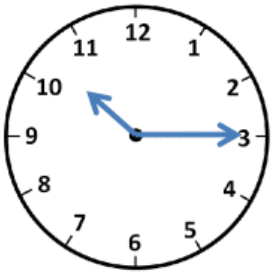

1:30

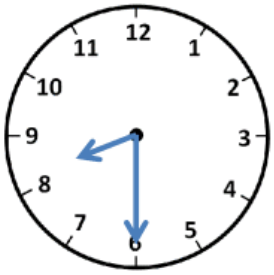

6:00

Τι ώρα είναι;

Όνομα:_____

1.

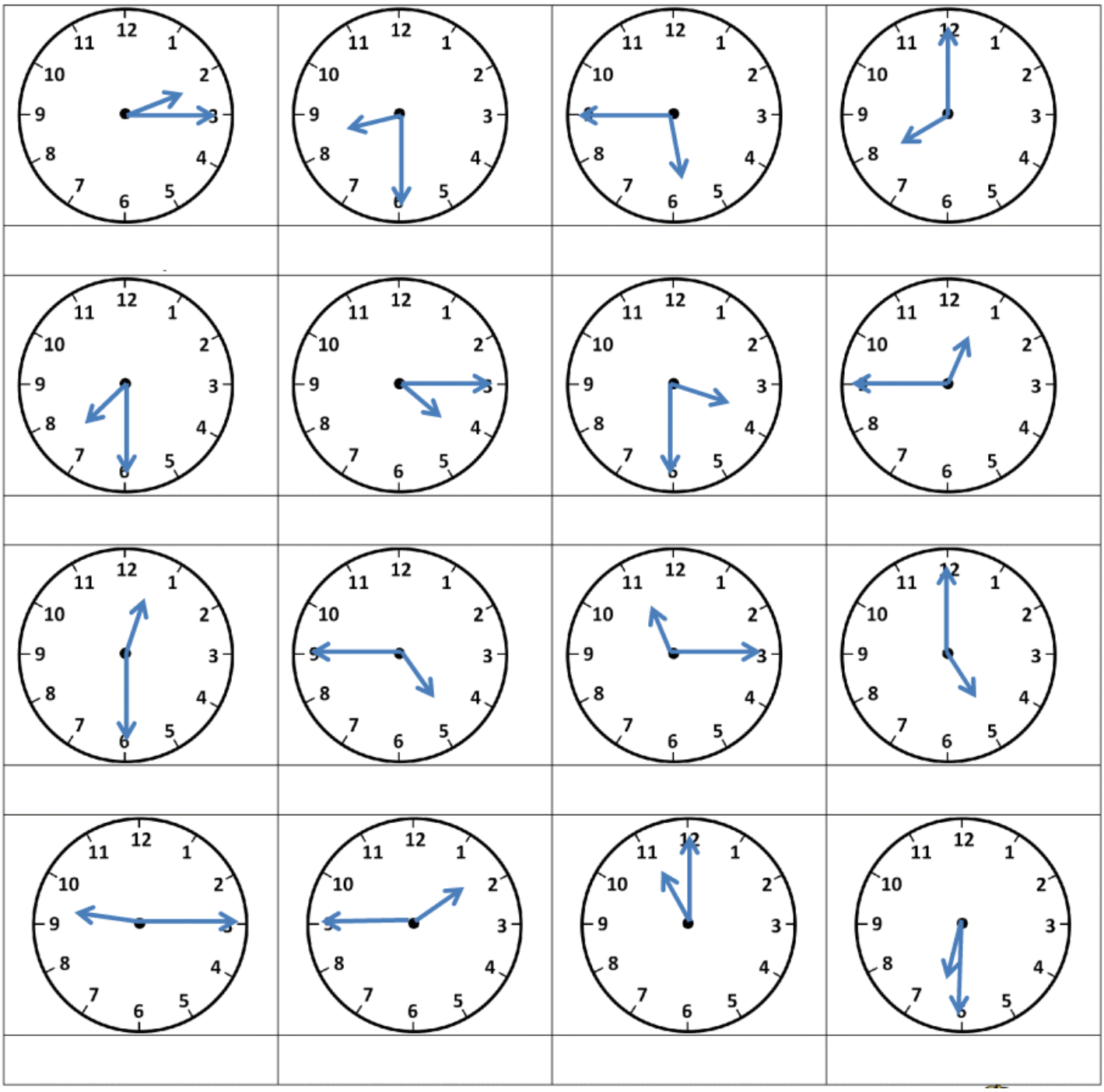

Γράψε κάτω από κάθε ρολόι τι ώρα είναι

Όνομα:_____

1. Κάνε τη σωστή αντιστοίχιση όπως το παράδειγμα

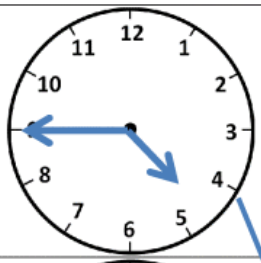	5 και τέταρτο	5:15
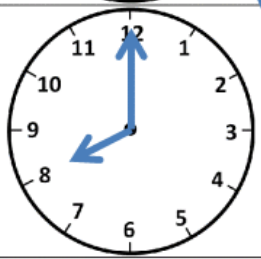	3 ακριβώς	4:45
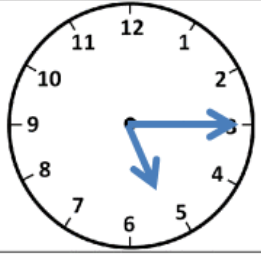	5 παρά τέταρτο	3:00
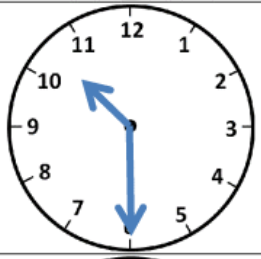	8 ακριβώς	10:30
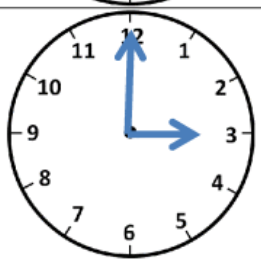	10 και μισή	8:00

Όνομα:_____

1. Τι ώρα είναι; Γράψε κάτω από κάθε ρολόι την ώρα

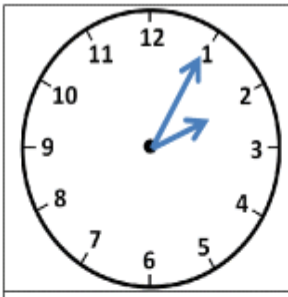	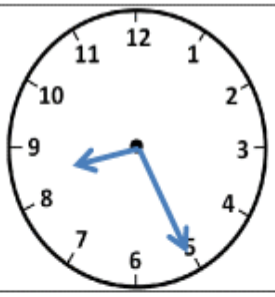	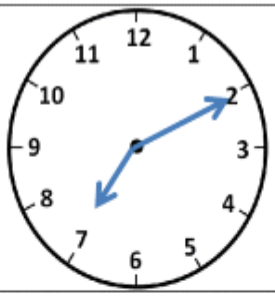	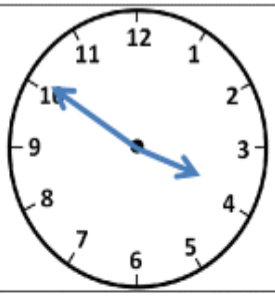
2:05			
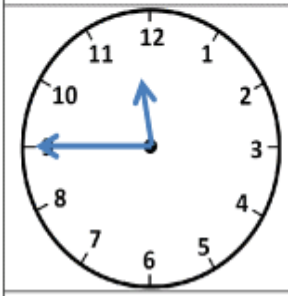	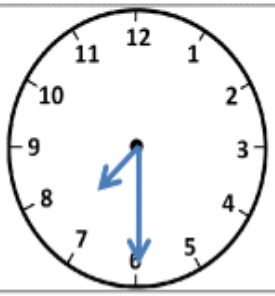	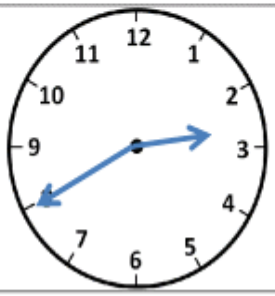	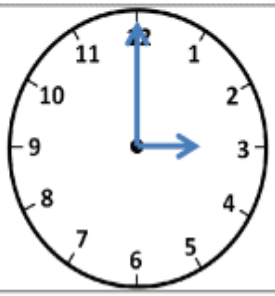
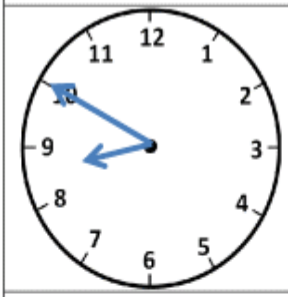	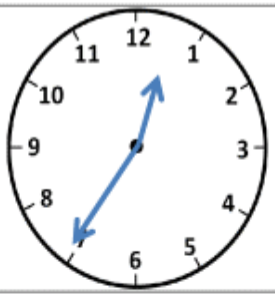	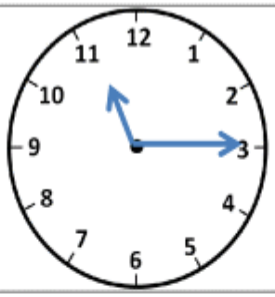	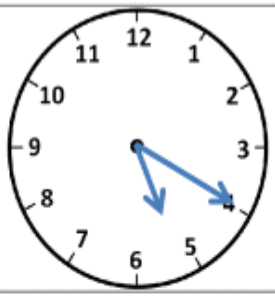
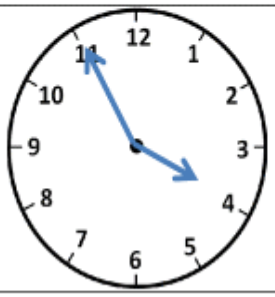	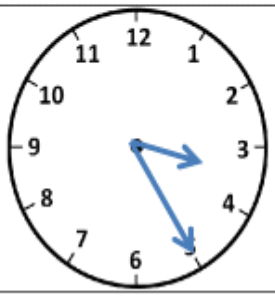	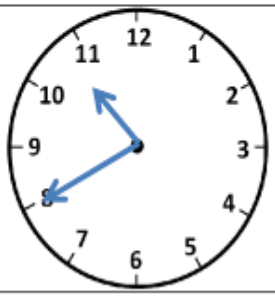	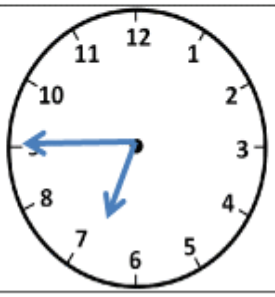